Section 13-3 The Pythagorean Theorem, Distance Formula, and Equation of a Circle

Students will be able to understand and explain

- Pythagorean theorem and its converse.
- Distance formula.
- Equation of a circle.

Pearson Copyright © 2020, 2016, 2012 Pearson Education, Inc. All Rights Reserved

Parts of a Right Triangle

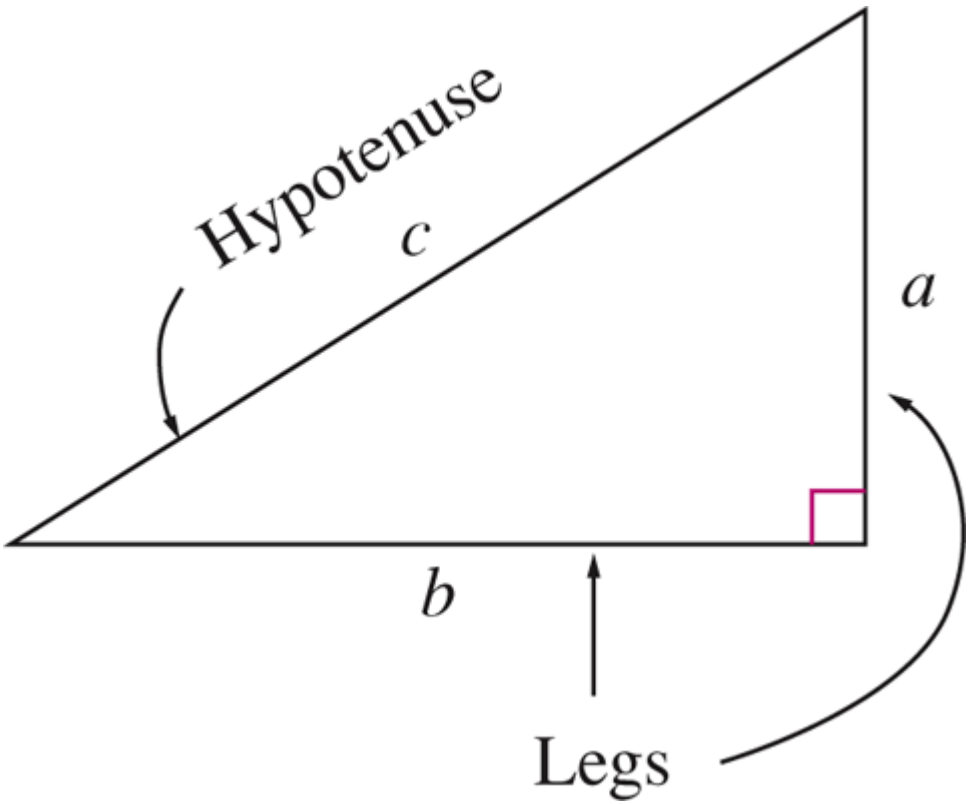

Pearson Copyright © 2020, 2016, 2012 Pearson Education, Inc. All Rights Reserved

Pythagorean Theorem

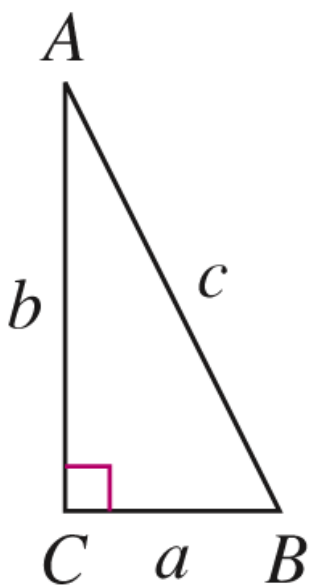

Given a right triangle with legs *a* and *b* and hypotenuse *c*, $c^2 = a^2 + b^2$.

If $\overline{BC} = 3 \text{ cm}$ and $\overline{AC} = 4 \text{ cm}$, what is the length of $\overline{AB}$?

$3^2 + 4^2 = c^2$

$9 + 16 = c^2$

$25 = c^2$

$5 = c$

Pearson Copyright © 2020, 2016, 2012 Pearson Education, Inc. All Rights Reserved

Converse of the Pythagorean Theorem

If ΔABC is a triangle with sides of lengths *a*, *b*, and *c* such that $c^2 = a^2 + b^2$, then ΔABC is a right triangle with the right angle opposite the side of length *c*.

Pearson Copyright © 2020, 2016, 2012 Pearson Education, Inc. All Rights Reserved

Example 1

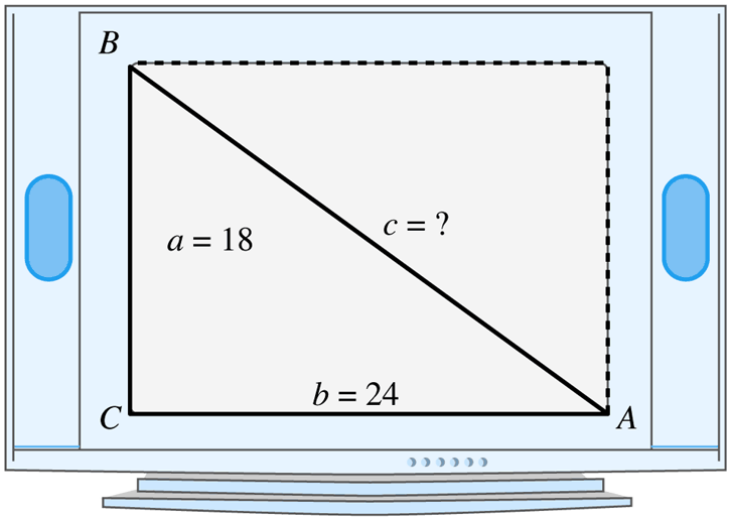

The size of a rectangular television screen is given as the length of the diagonal of the screen. If the length of the screen is 24 in. and the width is 18 in., what is the diagonal length?

$$c^2 = 18^2 + 24^2 \Rightarrow c^2 = 900 \Rightarrow c = 30$$

(To find c, take the square root of both sides of the equation.)

Pearson Copyright © 2020, 2016, 2012 Pearson Education, Inc. All Rights Reserved

Example 2

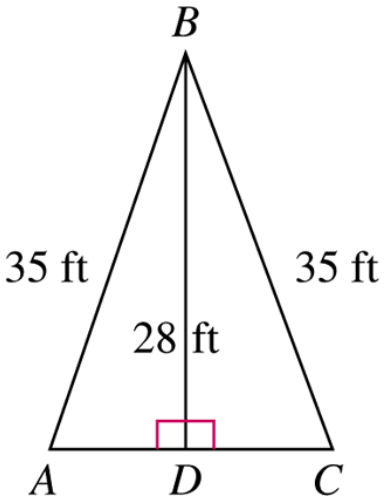

A pole, $\overline{BD}$, 28 ft high, is perpendicular to the ground. Two wires, $\overline{BC}$ and $\overline{BA}$, each 35 ft long, are attached to the top of the pole and to stakes *A* and *C* on the ground. If points *A, D,* and *C* are collinear, how far are the stakes *A* and *C* from each other?

$28^2 + (DC)^2 = 35^2$

$784 + (DC)^2 = 1225$

$(DC)^2 = 441$

$(DC) = 21$

So, AC = 2 x 21 = 42 ft.

Pearson Copyright © 2020, 2016, 2012 Pearson Education, Inc. All Rights Reserved

Example 3

Determine if the following can be the lengths of the sides of a right triangle:

a. 51, 68, 85 b. 2, 3, $\sqrt{13}$ c. 3, 4, 7

$$51^2 + 68^2 = 85^2 \qquad 2^2 + 3^2 = \left(\sqrt{13}\right)^2 \qquad 3^2 + 4^2 \neq 7^2$$

yes yes no

Pearson Copyright © 2020, 2016, 2012 Pearson Education, Inc. All Rights Reserved

The Distance Formula: An Application of the Pythagorean Theorem

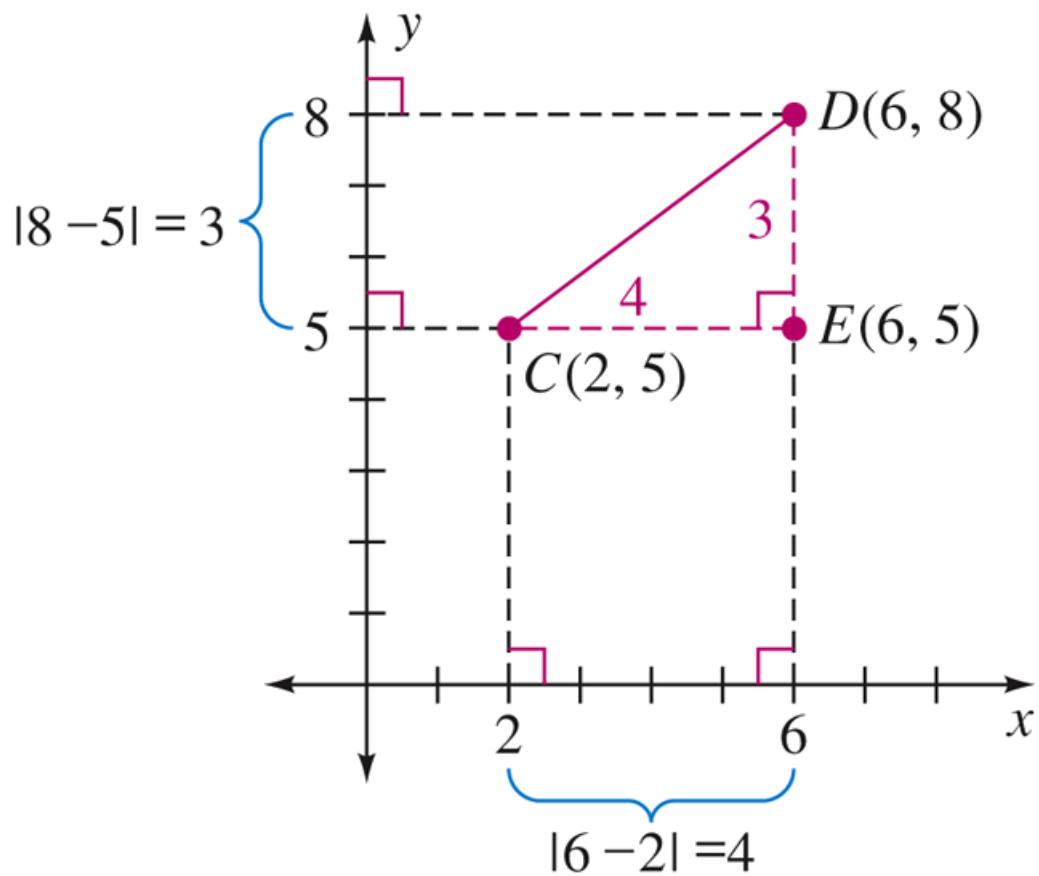

$$CD^2 = DE^2 + CE^2$$
$$= 3^2 + 4^2$$
$$= 5^2 = 25$$
$$CD = 5$$

Pearson Copyright © 2020, 2016, 2012 Pearson Education, Inc. All Rights Reserved

The Distance Formula

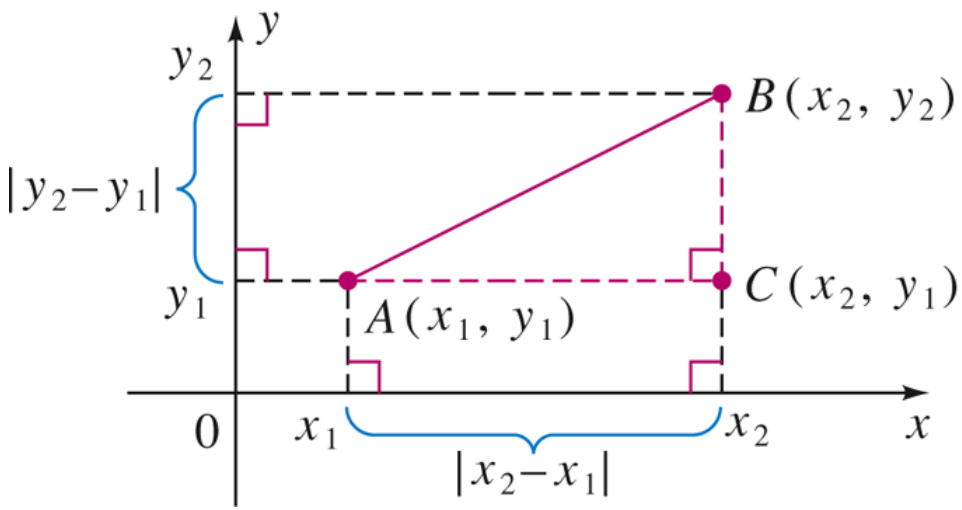

The distance between the points $A(x_1, y_1)$ and $B(x_2, y_2)$ is given by

$$AB = \sqrt{(x_2 - x_1)^2 + (y_2 - y_1)^2}$$

Pearson Copyright © 2020, 2016, 2012 Pearson Education, Inc. All Rights Reserved

Example 4 (1 of 2)

Show that $A(7,\ 4)$, $B(^{-}2,\ 1)$, and $C(10,^{-}4)$ are the vertices of an isosceles triangle. Then show that ΔABC is a right triangle.

$$AB = \sqrt{\left(^{-}2-7\right)^2 + (1-4)^2} = \sqrt{90}$$

$$BC = \sqrt{\left[10-\left(^{-}2\right)\right]^2 + \left(^{-}5-1\right)^2} = \sqrt{180}$$

$$AC = \sqrt{(10-7)^2 + \left(^{-}5-4\right)^2} = \sqrt{90}$$

$AB = AC$, so the triangle is isosceles.

Pearson Copyright © 2020, 2016, 2012 Pearson Education, Inc. All Rights Reserved

Example 4 (2 of 2)

$$\left(\sqrt{90}\right)^2 + \left(\sqrt{90}\right)^2 = \left(\sqrt{180}\right)^2$$

ΔABC is a right triangle with hypotenuse $\overline{BC}$.

Pearson Copyright © 2020, 2016, 2012 Pearson Education, Inc. All Rights Reserved

Using the Distance Formula to Develop the Equation of a Circle (1 of 2)

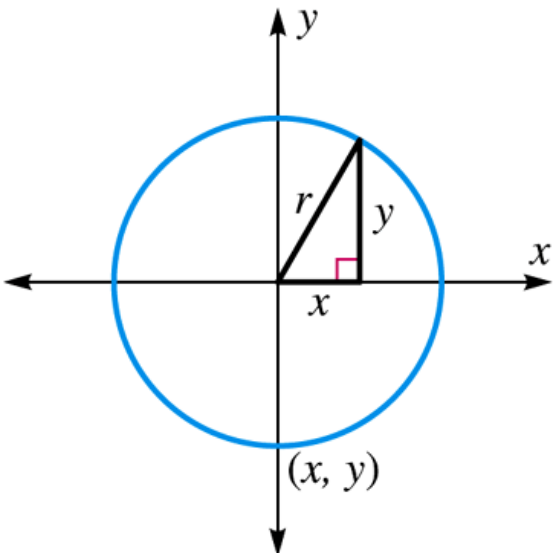

From the distance formula, we have

$$r = \sqrt{x^2 + y^2}.$$

The equation of a circle with the center at the origin and radius r is $r^2 = x^2 + y^2$.

Pearson Copyright © 2020, 2016, 2012 Pearson Education, Inc. All Rights Reserved

Using the Distance Formula to Develop the Equation of a Circle (2 of 2)

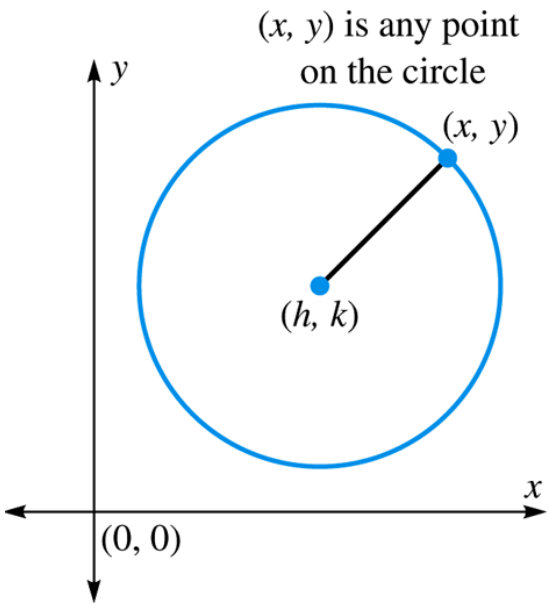

From the distance formula, we have

$$r = \sqrt{(x-h)^2 + (y-k)^2}.$$

The equation of a circle with the center (h,k) and radius r is $(x-h)^2 + (y-k)^2 = r^2$.

Pearson Copyright © 2020, 2016, 2012 Pearson Education, Inc. All Rights Reserved

Interesting Facts About Pythagoras

- He ran a “school” that was pretty much a cult
- Once you joined his cult, you couldn’t meet Pythagoras until after a 5 year initiation period where you were required to not speak.
- Members of the cult could not eat beans because the Pythagoreans believe that beans and humans were spawn from the same thing and so eating beans was the same as eating human flesh.

Pearson Copyright © 2020, 2016, 2012 Pearson Education, Inc. All Rights Reserved

Interesting Facts About Pythagoras

- Members had tons of rules to follow like you HAD to put on your right sandal before the left
- If you broke the rules, you were thrown out and a tombstone was erected to mourn your exile and death from the cult
- Very progressive in his thinking that women should be taught mathematics and philosophy
- Probably isn’t solely responsible for the findings that are attributed to him

Pearson Copyright © 2020, 2016, 2012 Pearson Education, Inc. All Rights Reserved

That ends section 13-3.

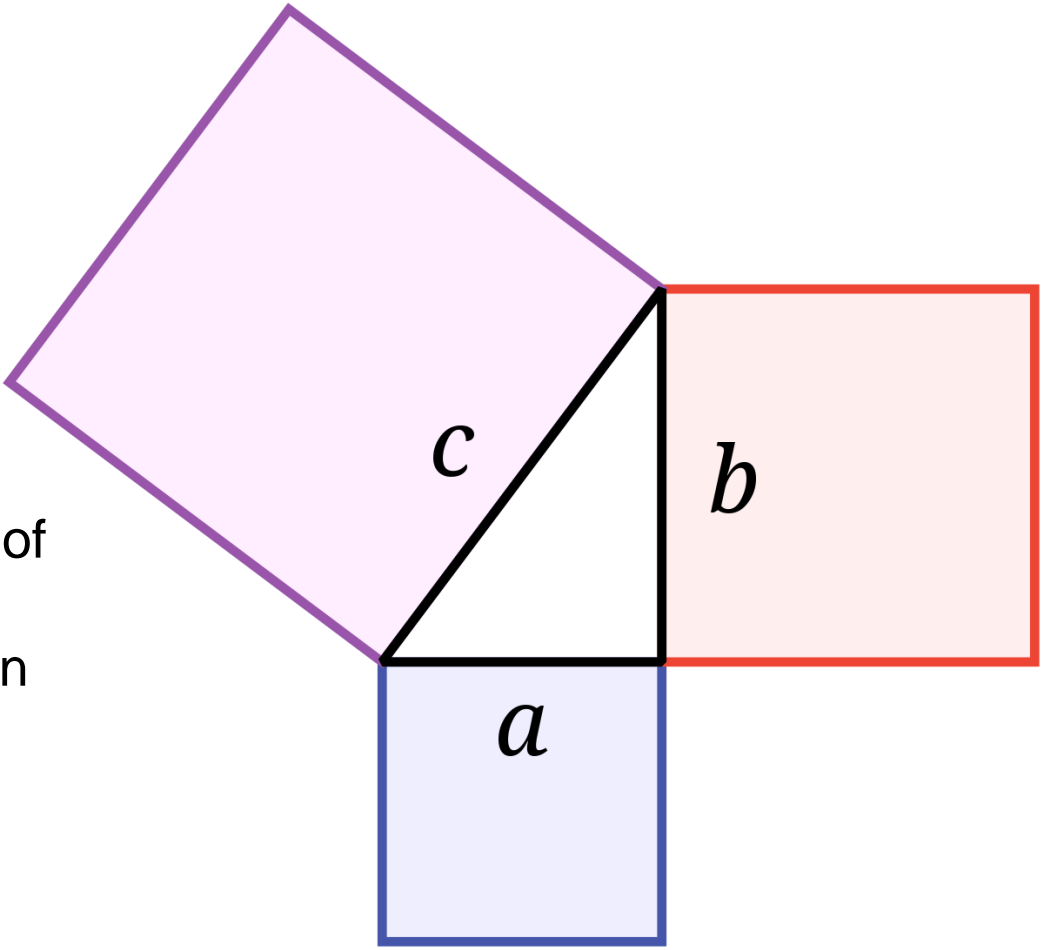

A visual proof of the Pythagorean Theorem.

This Photo by Unknown Author is licensed under CC BY-SA

Copyright © 2020, 2016, 2012 Pearson Education, Inc. All Rights Reserved